Learning Resources®

Create AND CRAFT

ages 3+

# Learn About Numbers

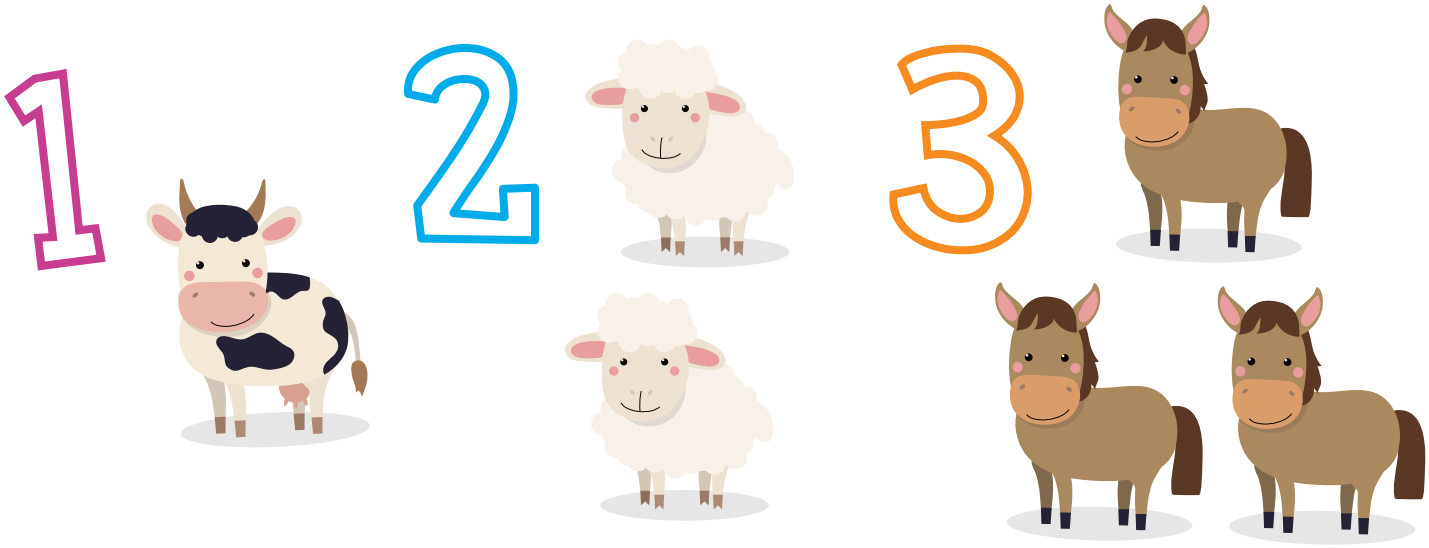


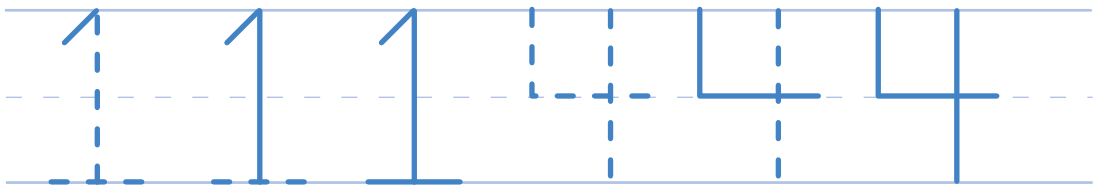


## Activity Book

# Numbers 1, 2, 3

1 1 1 1

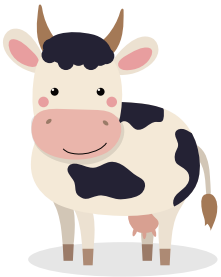

2 2 2

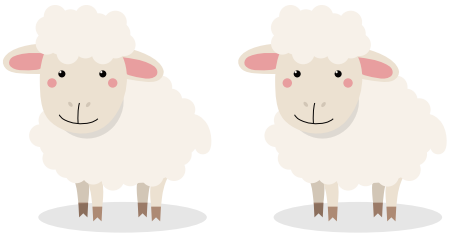

3 3 3 3

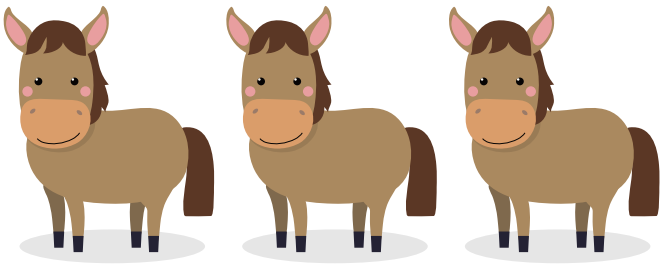

# Numbers 4, 5, 6

4 4 4 4

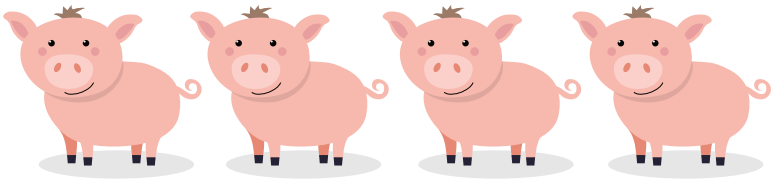

5 5 5 5

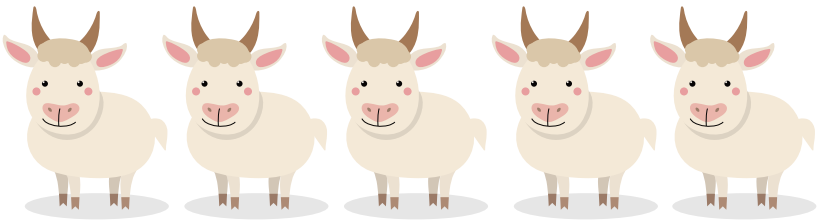

6 6 6

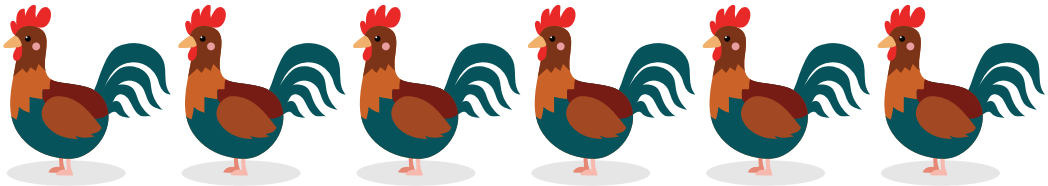

# Numbers 7, 8, 9

7 7 7

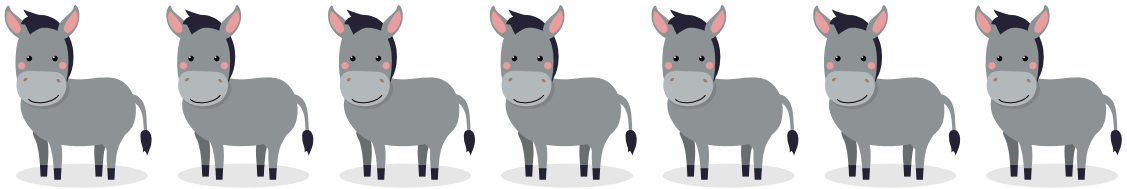

8 8 8

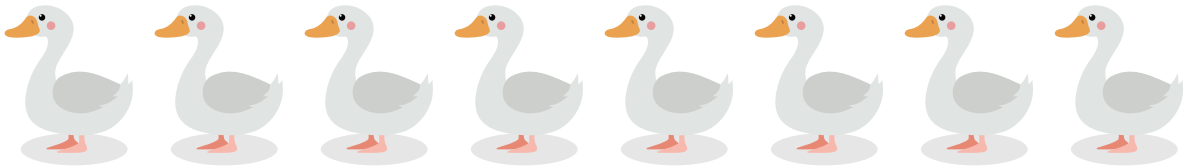

9 9 9

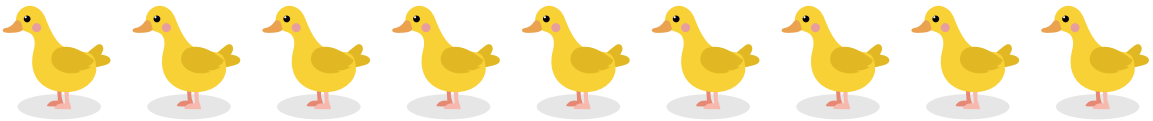

# Numbers 10, 11, 12

10 10 10

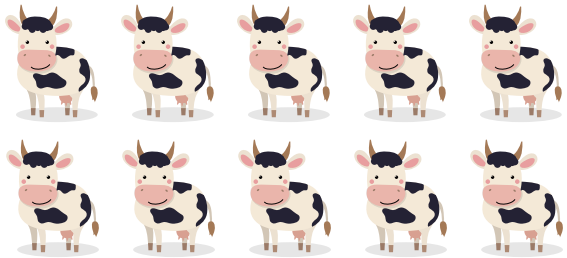

11 11 11

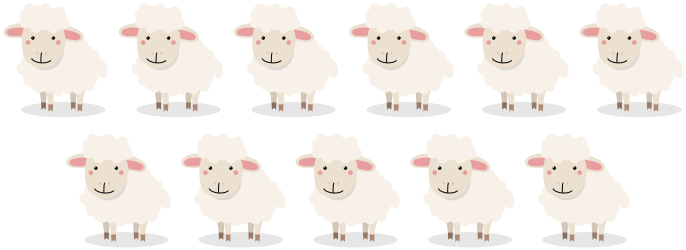

12 12 12

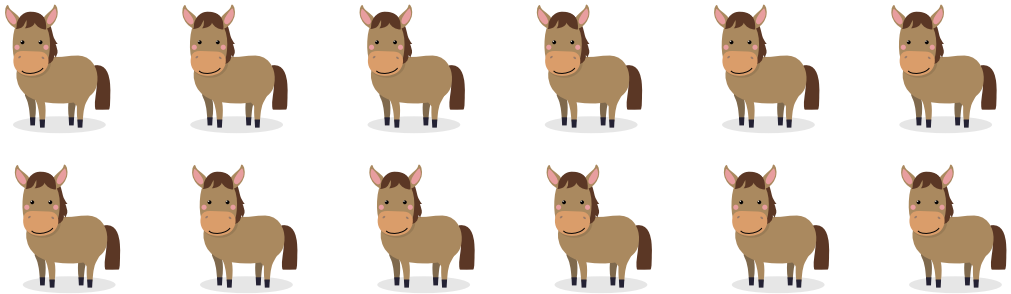

# Numbers 13, 14, 15

13 13 13

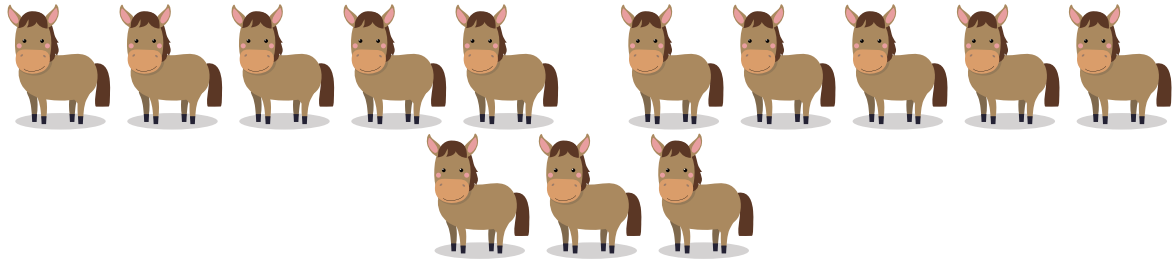

14 14 14

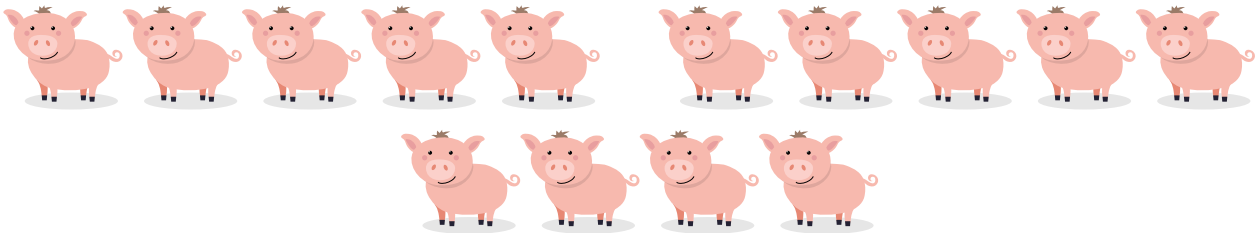

15 15 15

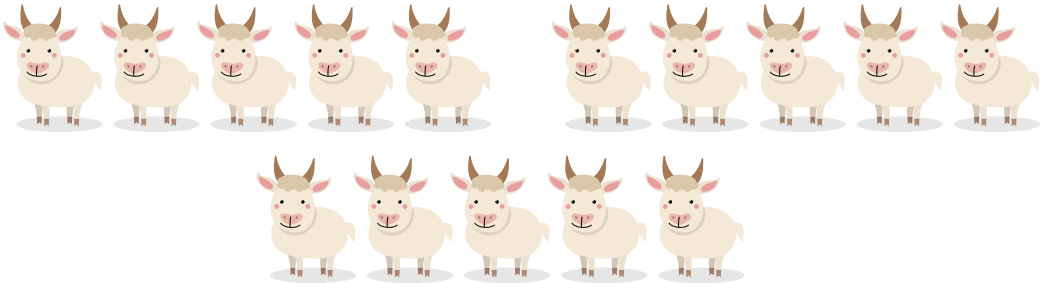

# Numbers 16, 17, 18

16 16 16

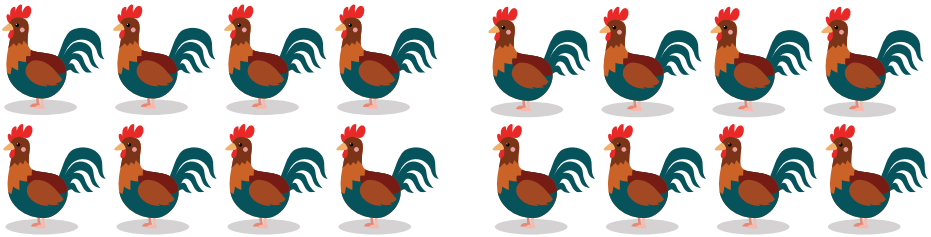

17 17 17

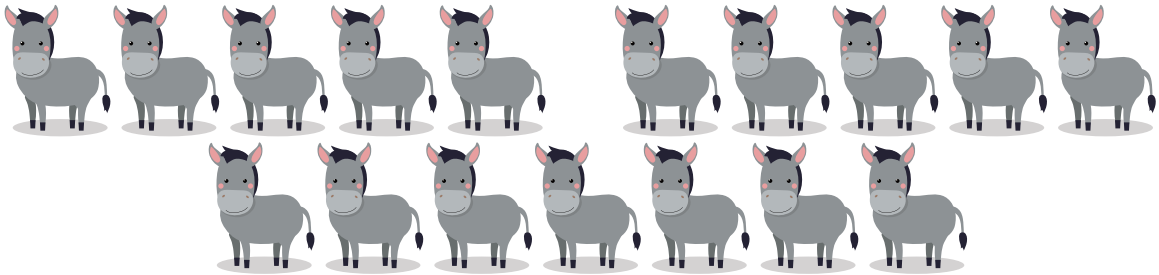

18 18 18

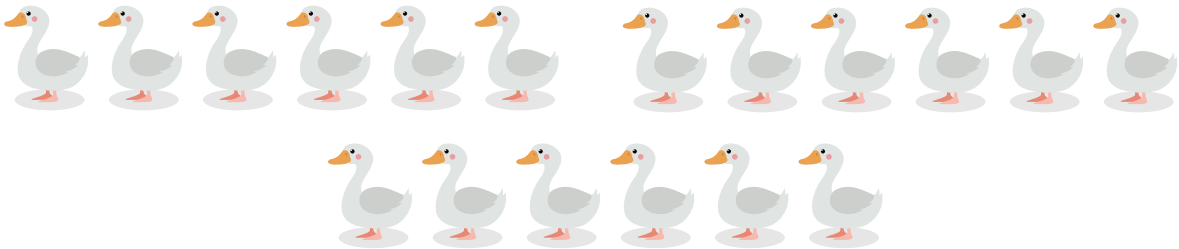

# Numbers 19-20

19 19 19

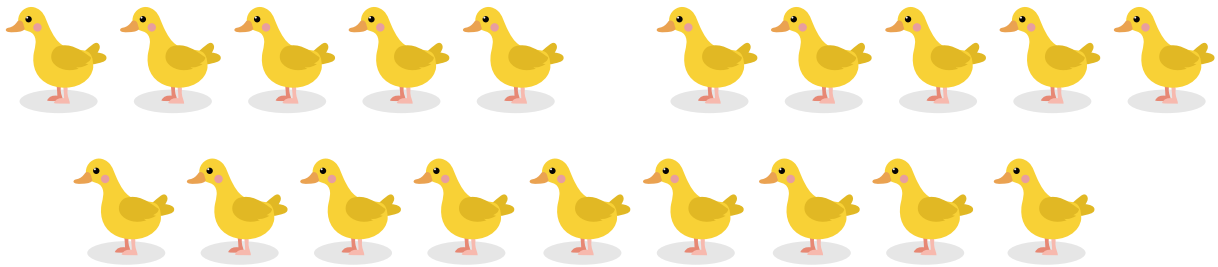

20 20 20

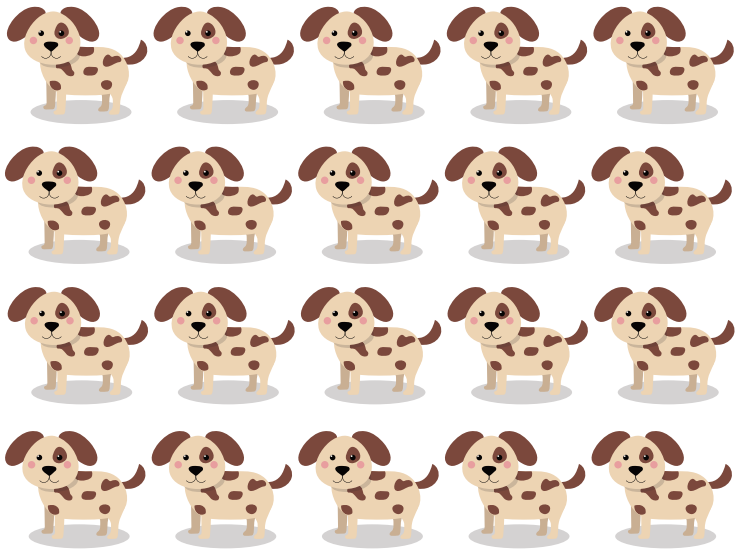

# Animals on the farm

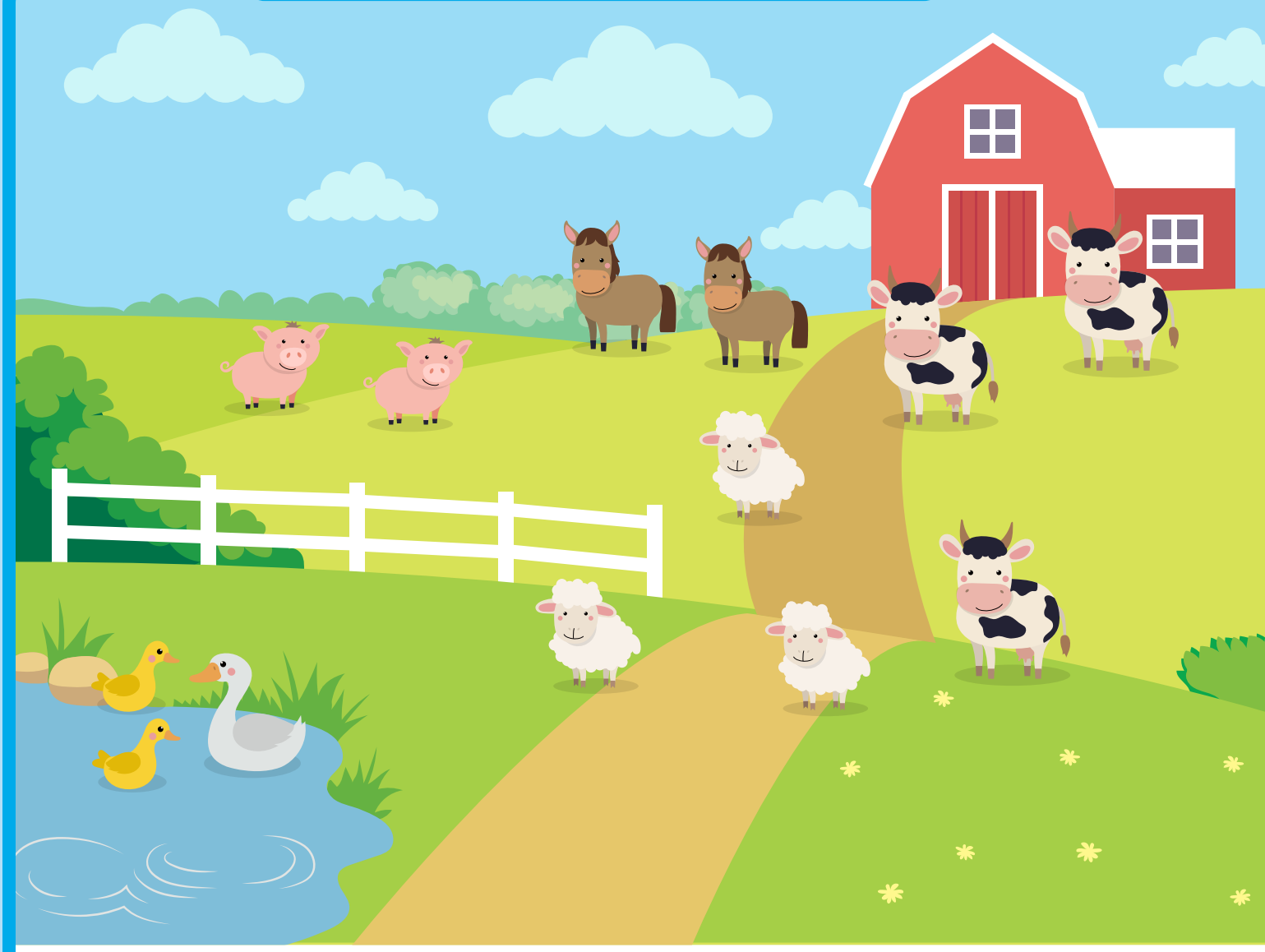

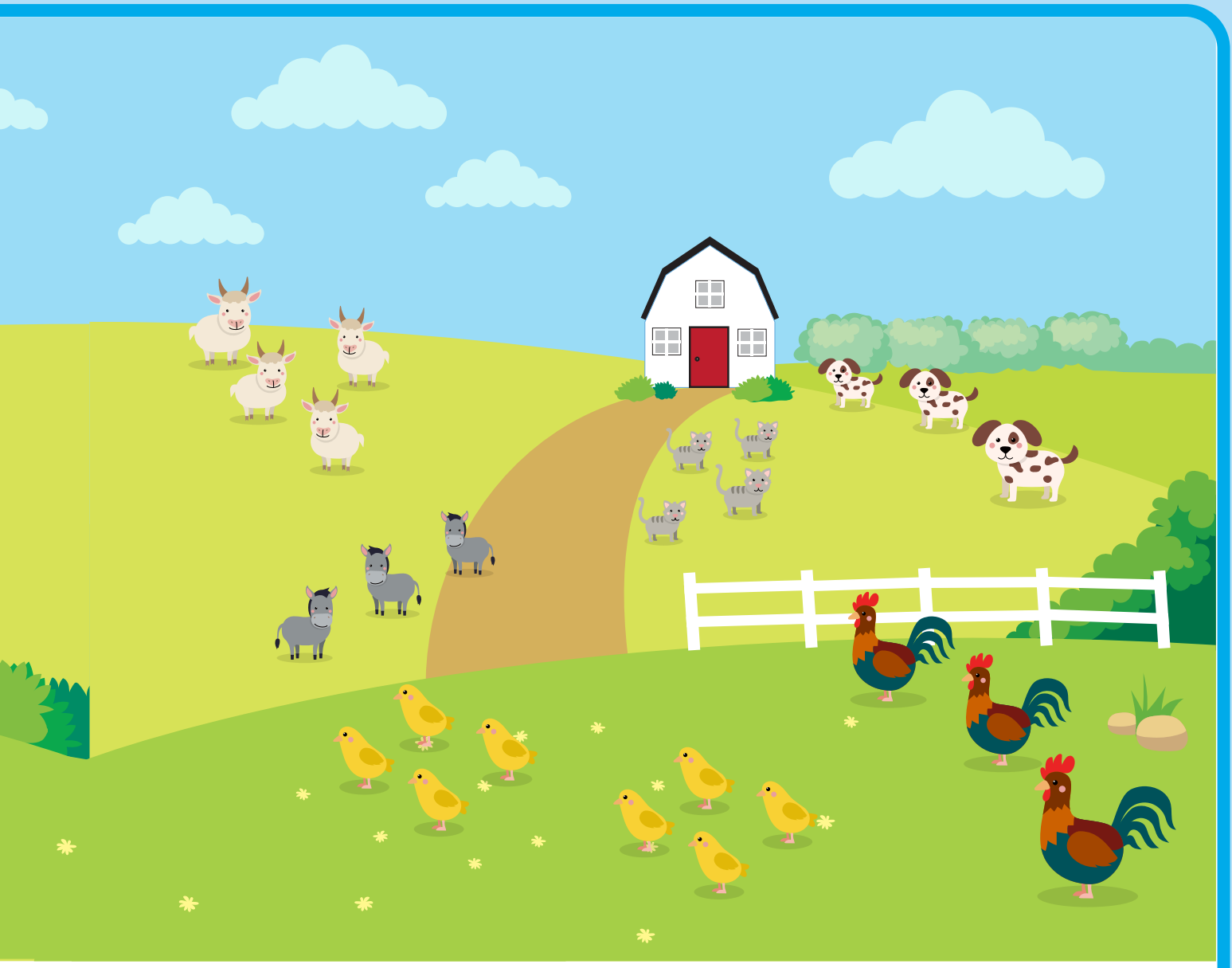

Count the animals to find the answer.

_____cows

_____pigs

_____ducks

_____sheep

_____horses

_____swan

_____cats

_____dogs

_____goats

_____roosters

_____donkeys

_____chicks

# Look at All the Animals

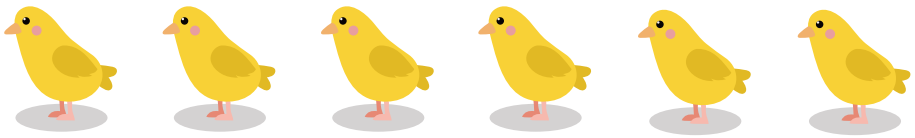

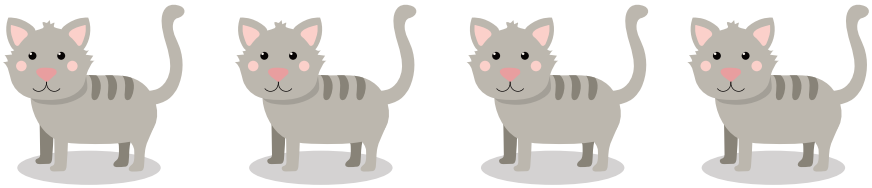

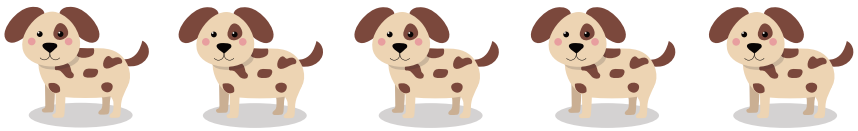

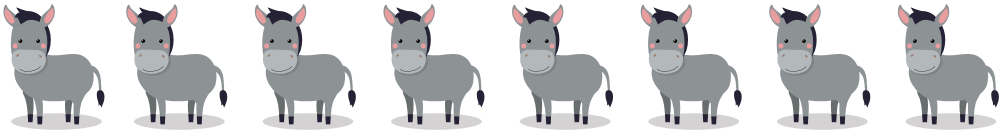

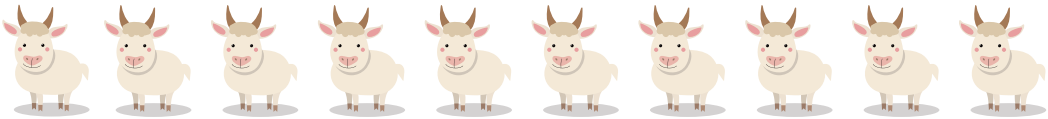

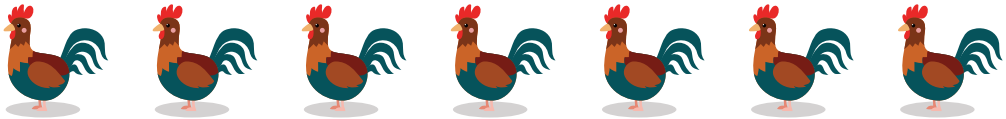

Count the animals and write the number in the box.

# On the Farm

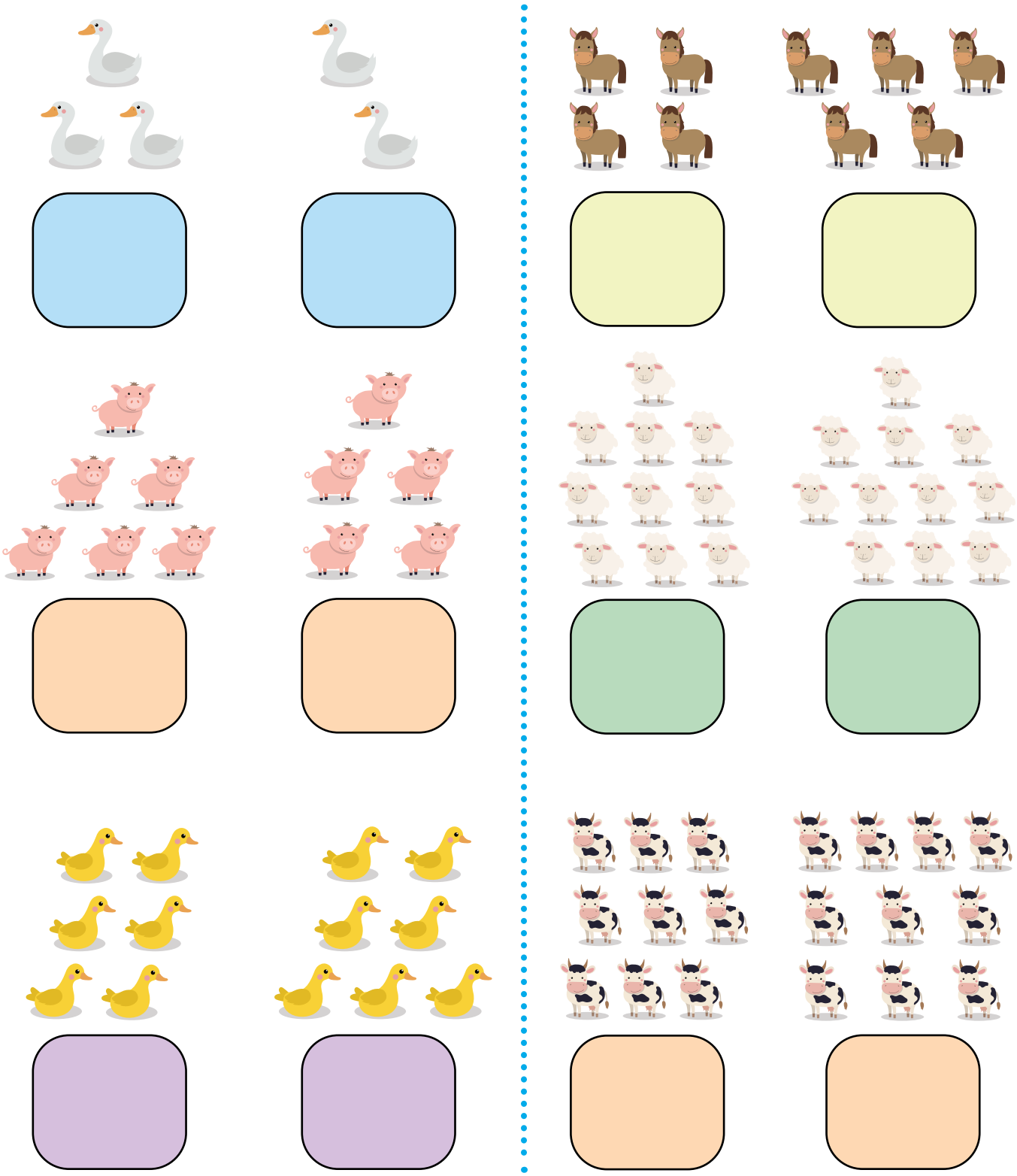

Count and write the number of animals in each group.
Circle the group with more.

# Farmer's Count

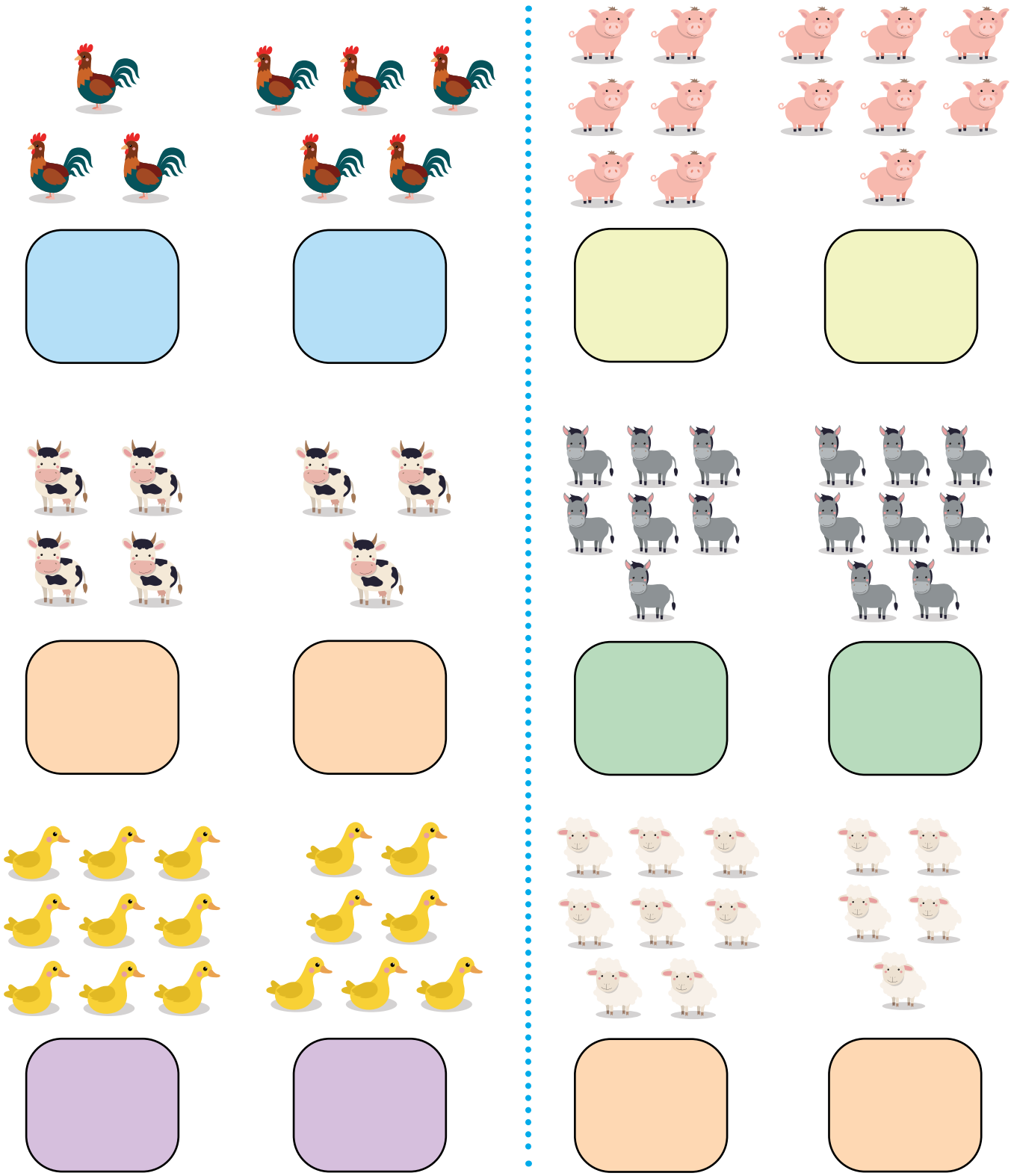

Count and write the number of animals in each group.
Circle the group with less.